回転体の見取り図

例題　次の立体を，直線ℓを軸として1回転させてできる回転体の見取り図をかけ。

(1)

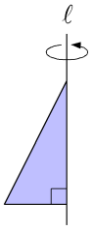

答

(2)

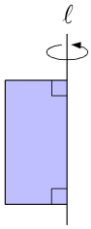

答

(3)

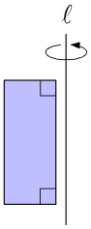

答

練習　次の立体を，直線ℓを軸として1回転させてできる回転体の見取り図をかけ。

(1)

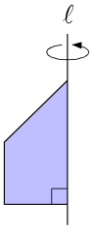

答

(2)

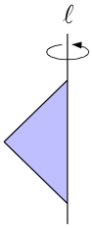

答

(3)

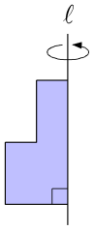

答

(4)

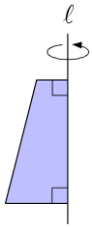

答

(5)

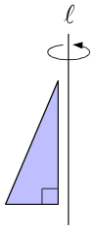

答

(6)

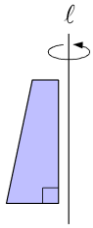

答

回転体の見取り図

例題　次の立体を，直線 ℓ を軸として1回転させてできる回転体の見取り図をかけ。

(1)

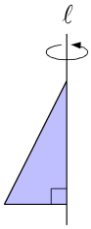

答

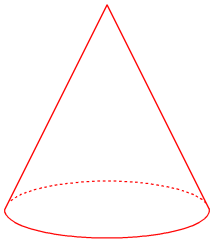

(2)

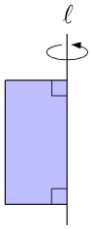

答

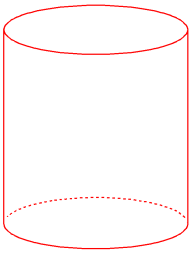

(3)

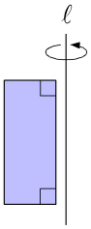

答

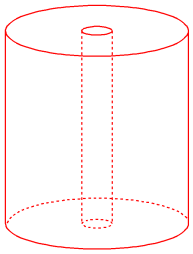

練習　次の立体を，直線 ℓ を軸として1回転させてできる回転体の見取り図をかけ。

(1)

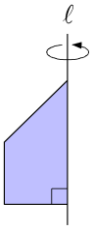

答

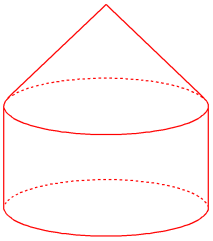

(2)

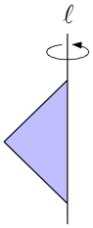

答

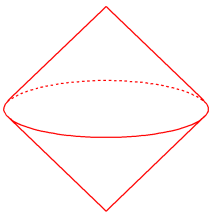

(3)

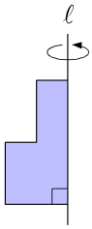

答

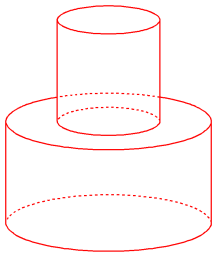

(4)

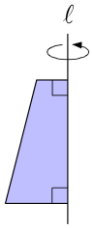

答

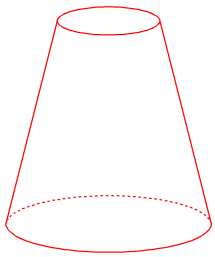

(5)

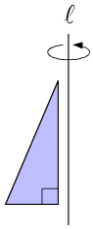

答

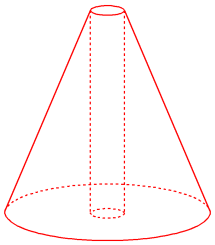

(6)

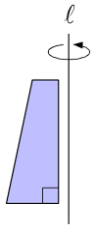

答

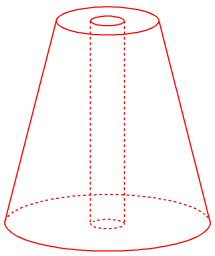